Time to the half hour

1

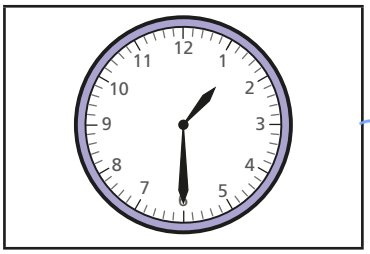

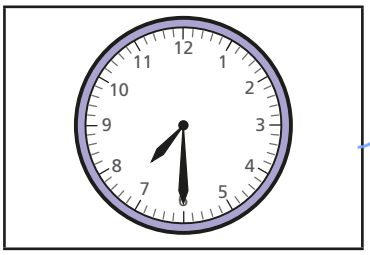

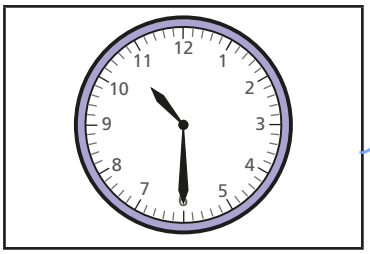

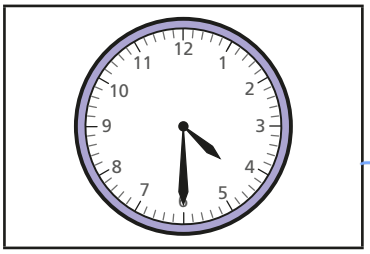

Match the clocks to the times.

half past 7

half past 10

half past 1

half past 4

2 Match the clocks to the times.

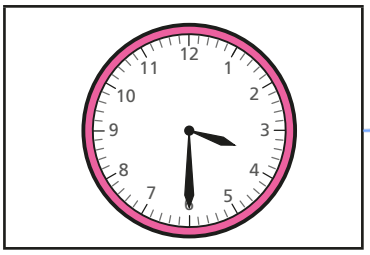

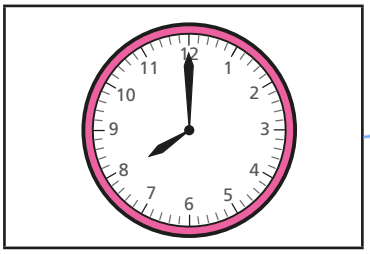

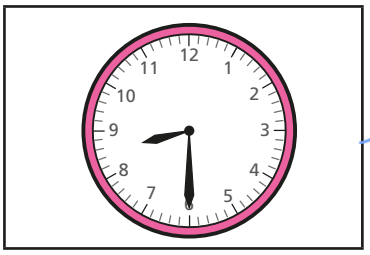

8 o'clock

half past 8

half past 3

3 Tick the time that matches the clock.

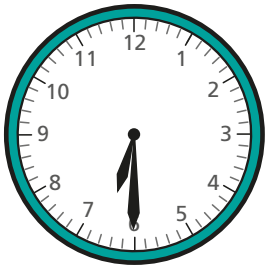

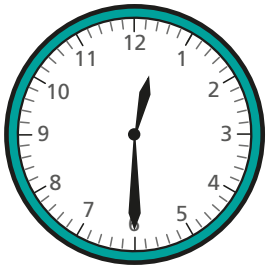

6 o'clock

half past 6 ✓

6 o'clock

half past 12 ✓

4 Complete the pattern.

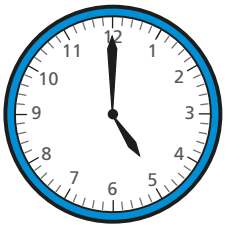

5 o'clock

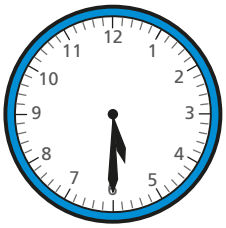

half past 5

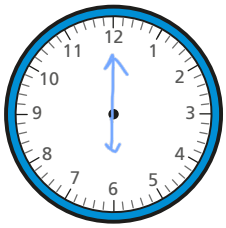

6 o'clock

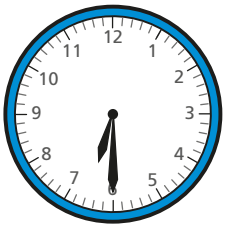

half past 6

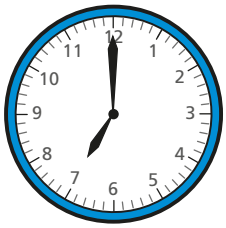

7 o'clock

What time comes next?

© White Rose Maths 2020