Telling time to 5 minutes

1 Complete the table.

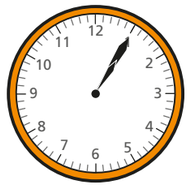	5 past 1
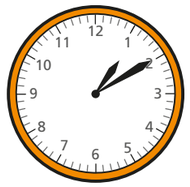	☐ past 1
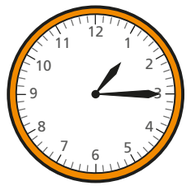	
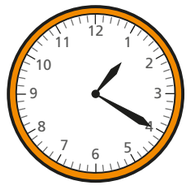	
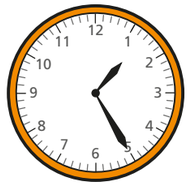	
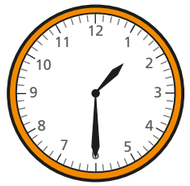	

2 Complete the table.

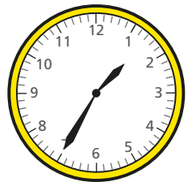	25 to 2
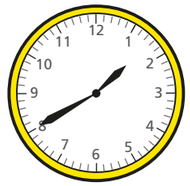	☐ to 2
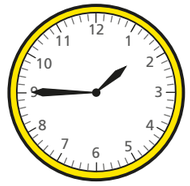	
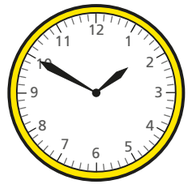	
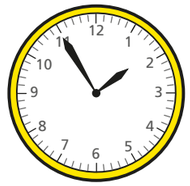	
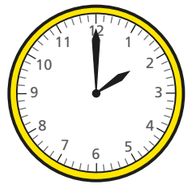	

© White Rose Maths 2020

3 Write the time shown on each clock.

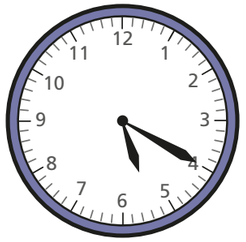

_____

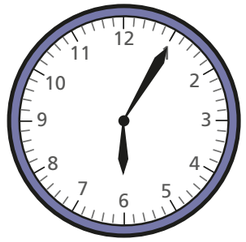

_____

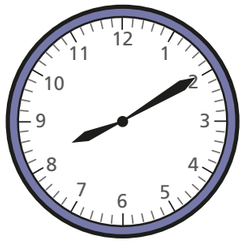

_____

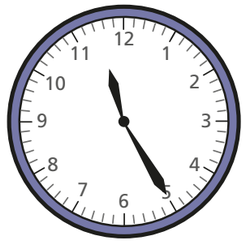

_____

4 Write the time shown on each clock.

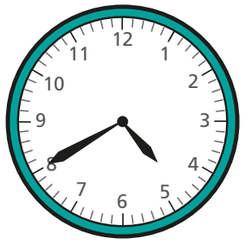

_____

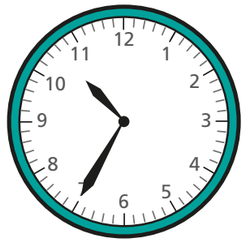

_____

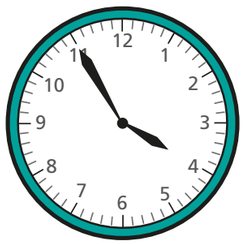

_____

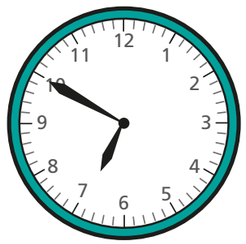

_____

5 Jack and Mo read the time on the clock.

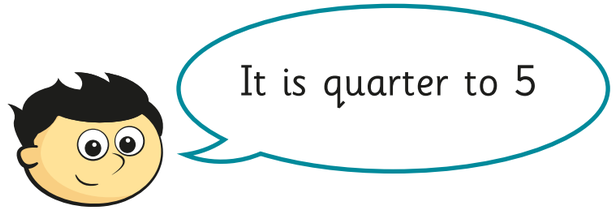

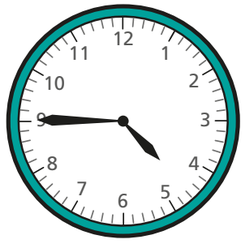

Jack

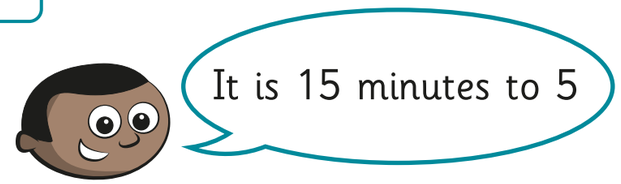

Mo

Who is correct? _____

How do you know?

6

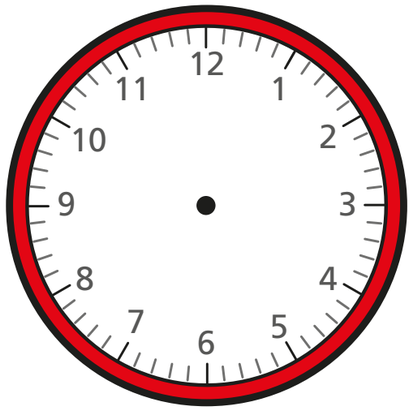

Draw on the clock to show 25 minutes past 3

© White Rose Maths 2020