Odd and Even Numbers

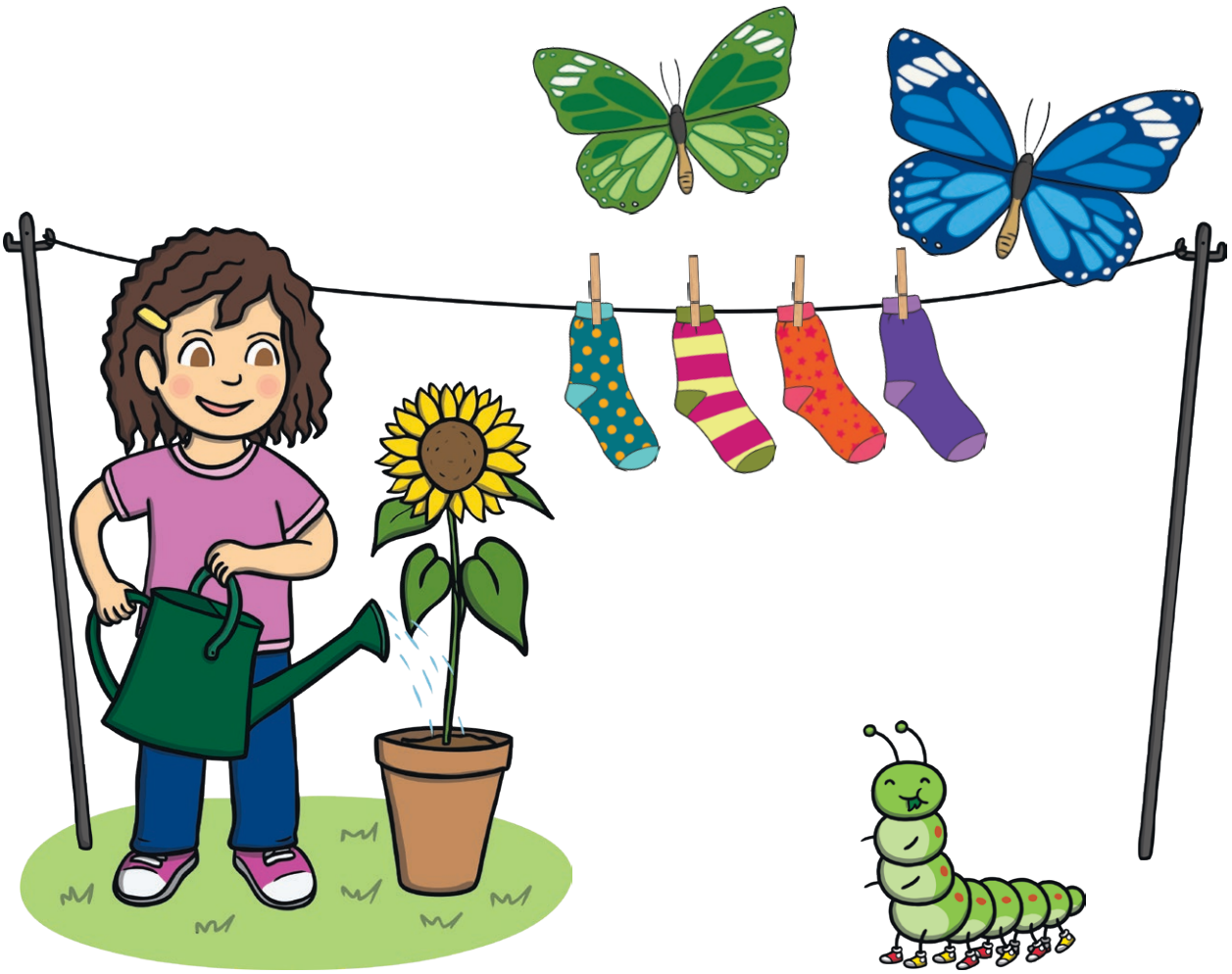

Activity Booklet

Name:

twinkl

Caterpillar Odd and Even Numbers

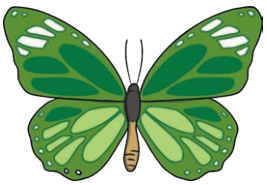

Even numbers end in 0, 2, 4, 6 or 8.

Odd numbers end in 1, 3, 5, 7 or 9.

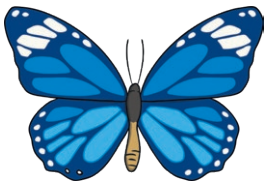

On this caterpillar, colour the even numbers **green** and the odd numbers **blue**.

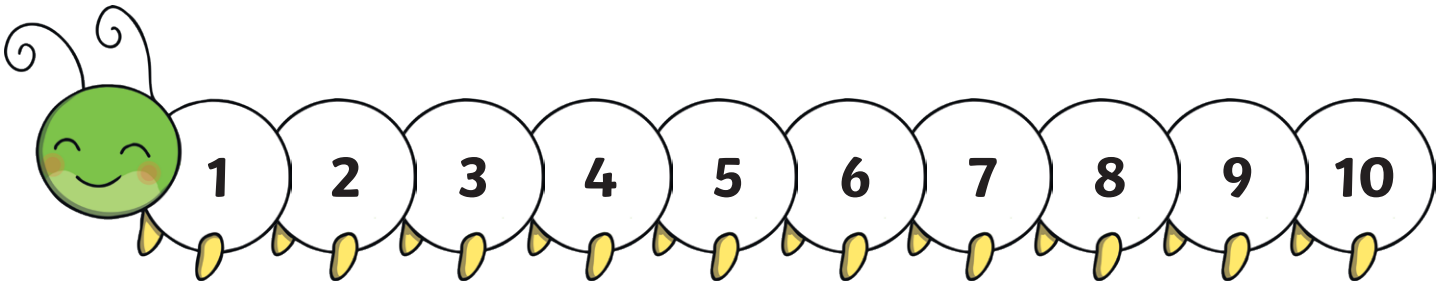

Would 11 be an odd or even number? _____

Would 20 be an odd or even number? _____

On this caterpillar, fill in the **even** numbers.

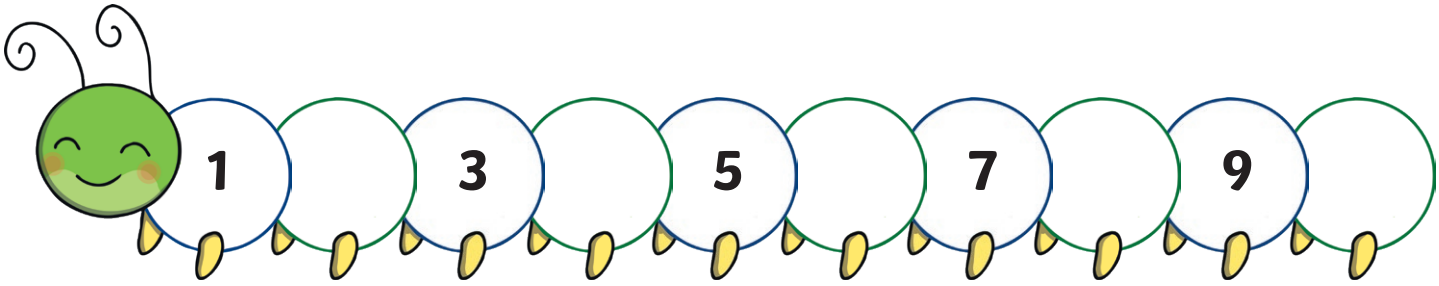

On this caterpillar, fill in the **odd** numbers.

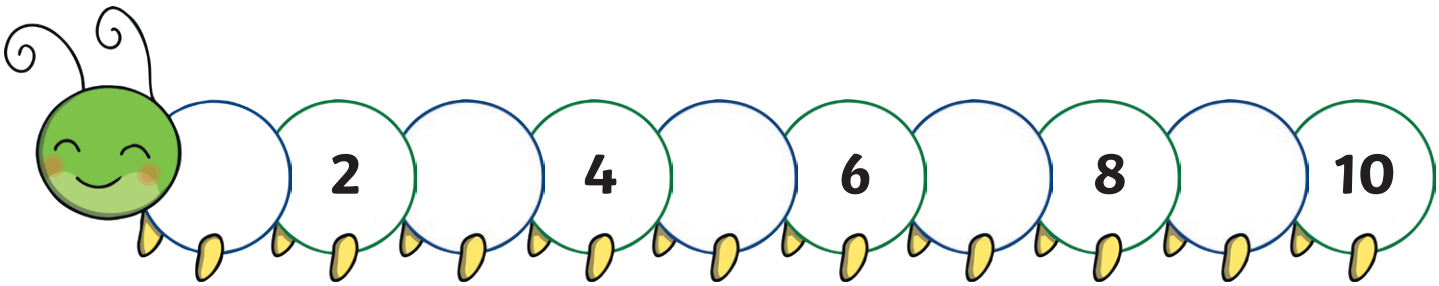

visit twinkl.com

Odd and Even Ladybirds

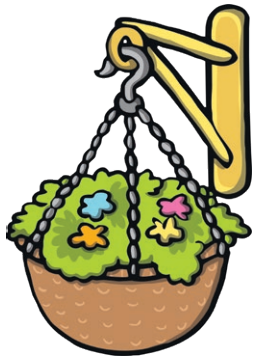

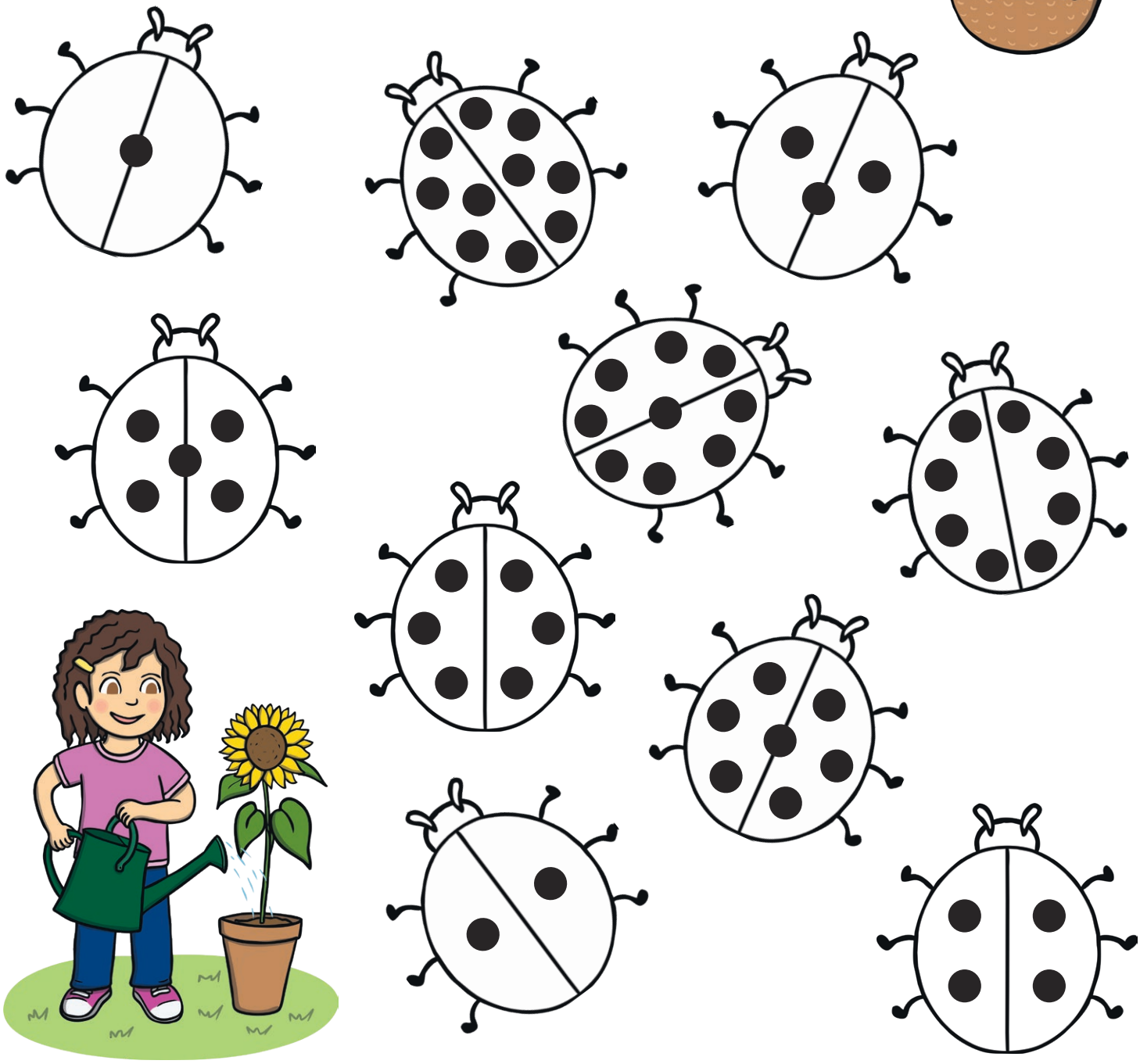

There are lots of ladybirds in the garden. Count the spots and colour the ladybirds.

Colour the ladybirds with an even number of spots **yellow**.

Colour the ladybirds with an odd number of spots **red**.

What odd numbers did you find on the **red** ladybirds?

What even numbers did you find on the **yellow** ladybirds?

visit twinkl.com

What's for Dinner?

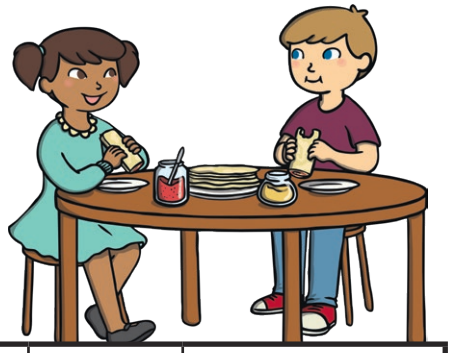

Pair the food items shown below by drawing circles around them. Then, write the number of items and say whether it is odd or even. The first one has been done for you.

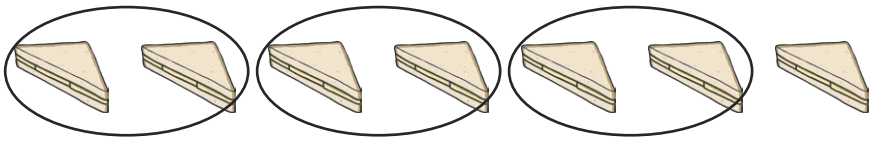	7	(odd) even
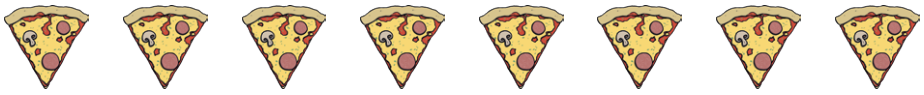		odd even
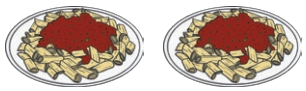		odd even
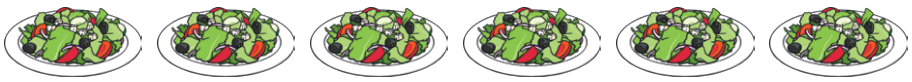		odd even
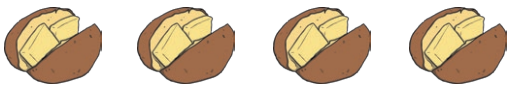		odd even
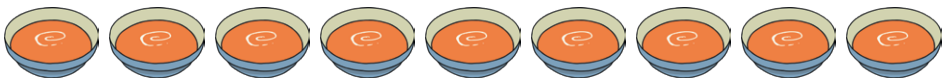		odd even
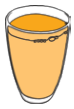		odd even
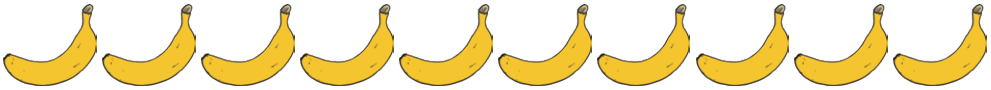		odd even
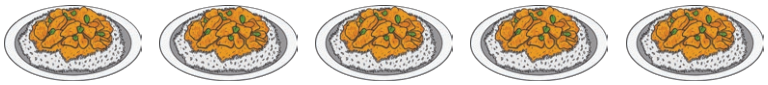		odd even
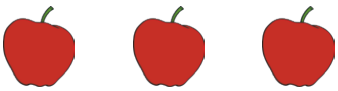		odd even

visit twinkl.com

Odd Socks Activity for Odds and Evens

Count the socks and then pair them up. Is there an odd sock?

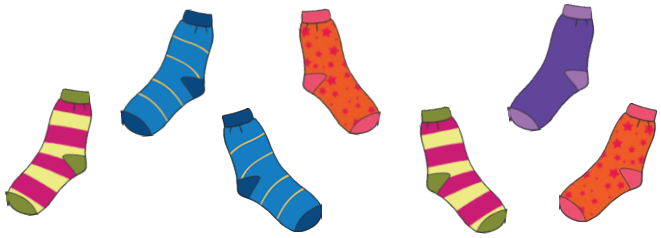	How many socks are there? ☐ Is there an odd one out? **yes** **no** Is there an odd or even number of socks? **odd** **even**
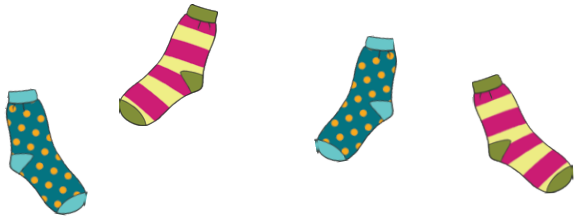	How many socks are there? ☐ Is there an odd one out? **yes** **no** Is there an odd or even number of socks? **odd** **even**
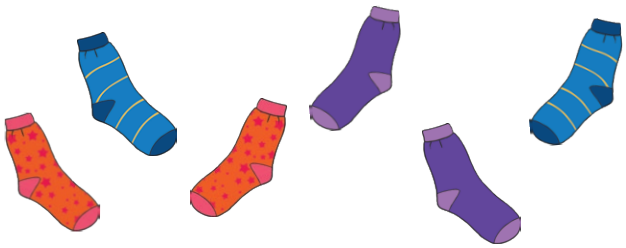	How many socks are there? ☐ Is there an odd one out? **yes** **no** Is there an odd or even number of socks? **odd** **even**
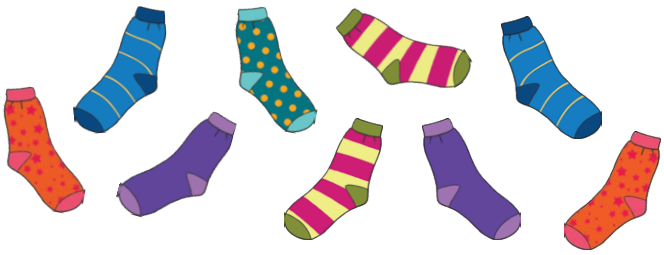	How many socks are there? ☐ Is there an odd one out? **yes** **no** Is there an odd or even number of socks? **odd** **even**
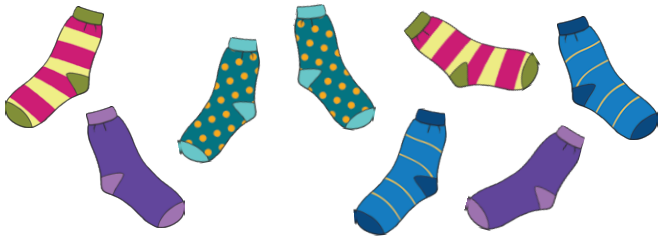	How many socks are there? ☐ Is there an odd one out? **yes** **no** Is there an odd or even number of socks? **odd** **even**

Draw an **odd** number of socks.	Draw an **even** number of socks.

visit twinkl.com

Odds and Evens Sandcastles Activity

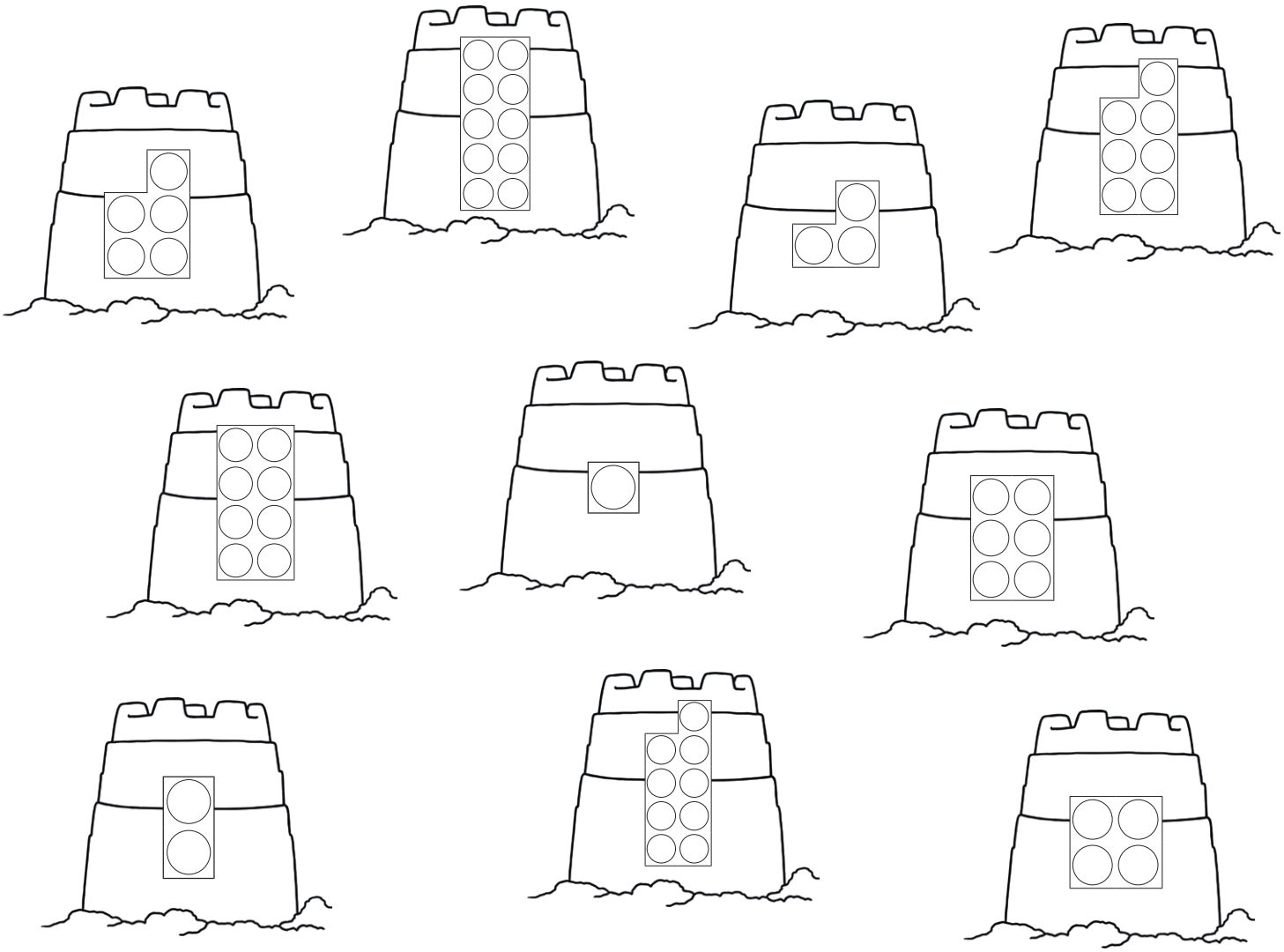

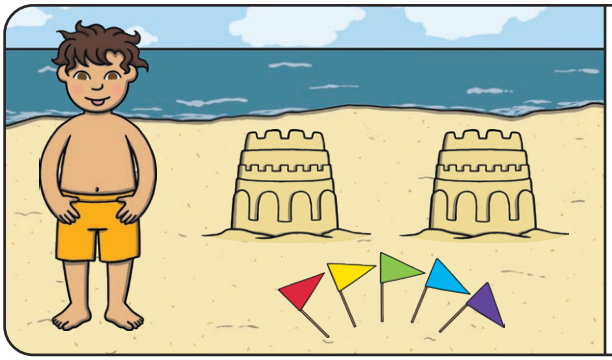

Colour the sandcastles below. Choose two different colours, one for the odd and one for the even sandcastles. Record the colours below to remind yourself.

Odd sandcastles ☐ Even sandcastles ☐

Tim is building 2 sandcastles.

He has 5 flags. Tim wants to know:

Is 5 an odd or even number? _____

visit twinkl.com